Reading a Bar Graph Name:

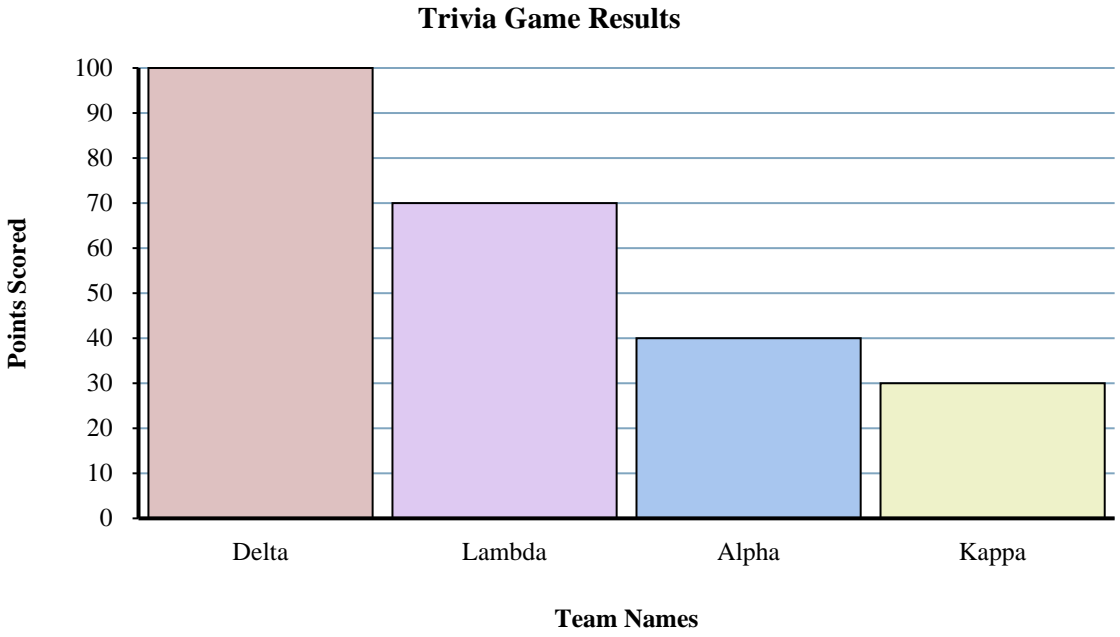

At the 'Brain Drain' championships teams earned points for answering trivia questions. Their final scores are shown below. Use the graph to answer the questions.

1) Which team scored the most points?

2) Which team scored the fewest points?

3) Did team Lambda or team Alpha score fewer points?

4) What is the total number of points earned in the game?

5) Did team Kappa or team Lambda score more points?

6) How many points did team Delta score?

7) What is the combined points scored by Kappa and Alpha?

8) How many fewer points did team Kappa score than team Delta?

9) Which team scored 30 points?

10) What is the difference in the number of points Delta scored and the number Alpha scored?

Answers

1. _____
2. _____
3. _____
4. _____
5. _____
6. _____
7. _____
8. _____
9. _____
10. _____

1-10	90	80	70	60	50	40	30	20	10	0

Reading a Bar Graph

Name: **Answer Key**

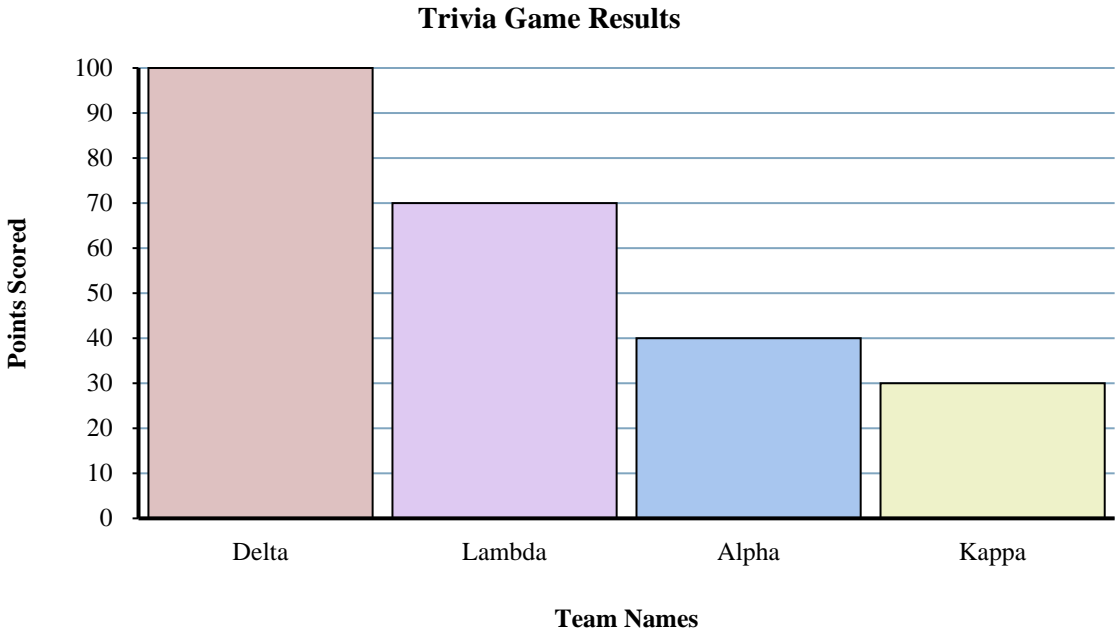

At the 'Brain Drain' championships teams earned points for answering trivia questions. Their final scores are shown below. Use the graph to answer the questions.

1) Which team scored the most points?

2) Which team scored the fewest points?

3) Did team Lambda or team Alpha score fewer points?

4) What is the total number of points earned in the game?

5) Did team Kappa or team Lambda score more points?

6) How many points did team Delta score?

7) What is the combined points scored by Kappa and Alpha?

8) How many fewer points did team Kappa score than team Delta?

9) Which team scored 30 points?

10) What is the difference in the number of points Delta scored and the number Alpha scored?

Answers

1. **Delta**
2. **Kappa**
3. **Alpha**
4. **240**
5. **Lambda**
6. **100**
7. **70**
8. **70**
9. **Kappa**
10. **60**

1-10	90	80	70	60	50	40	30	20	10	0